Unit : - Place value (First week)

No. of Periods : 6

❖ Read and understand the page numbers 8 and 9 in your text book.

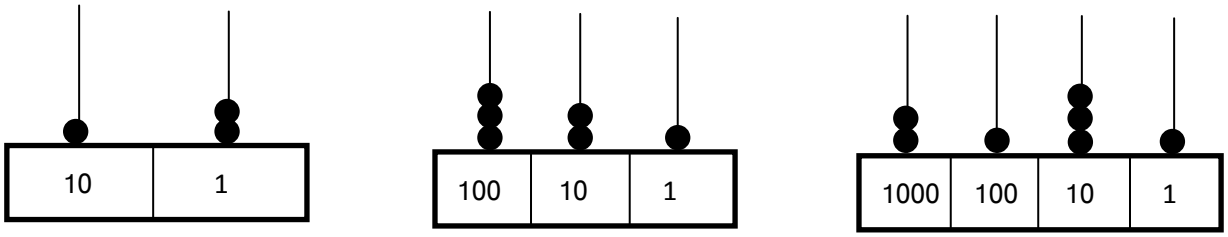

❖ According to that, write the values represented by the following abacuses.

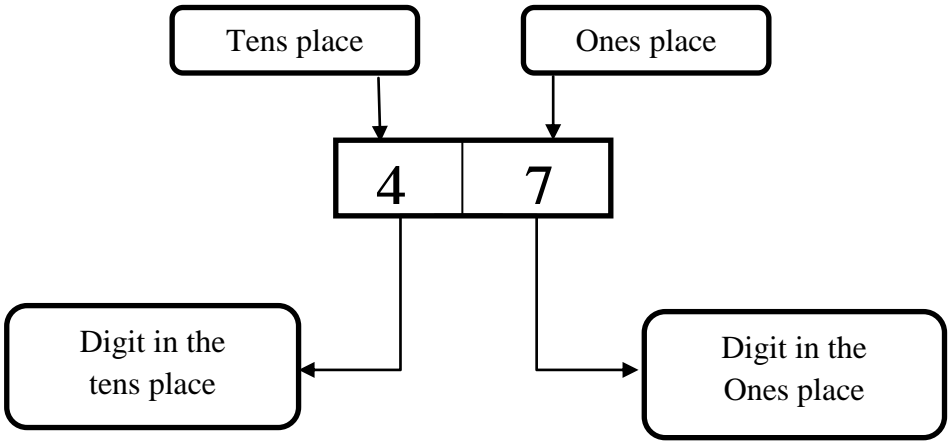

❖ Represent the following numbers on abacuses.

1) 35 2) 403 3) 1374

❖ Understand the Example 1 in page number 10 in your text book.

❖ Complete the Exercise 2.1 in your text book.

❖ Read and understand the page numbers 11, 12 and 13 in your text book.

Place	Place value
Ones place	1
Tens place	10
Hundreds place	100
Thousands place	1000

❖ Write a number of 4 digits. Write down the place, place value, value represented by each digit in that number.

Example :- 4 352

Digit	Place	Place value	The value represented
2	Ones place	1	2
5	Tens place	10	50
3	Hundreds place	100	300
4	Thousands place	1000	4000

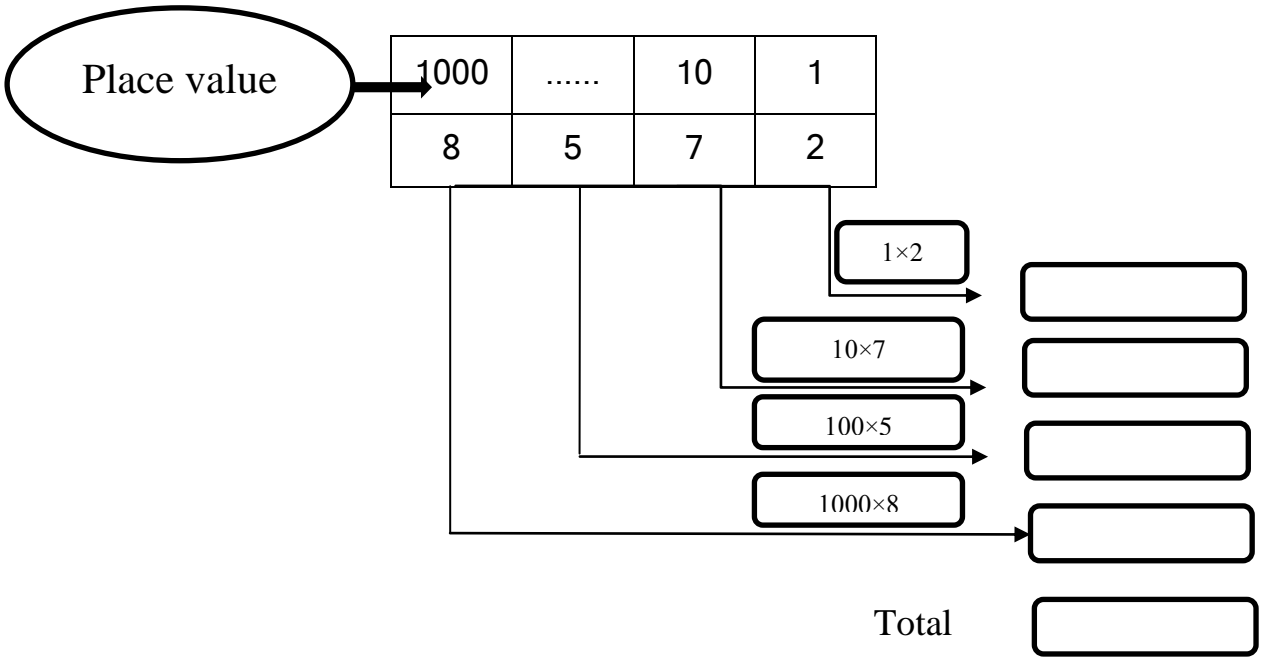

❖ Fill in the blanks by finding the place value.

- In the number 7 432,

1) What is the name of the place corresponding to the position of digit 4?
2) What is the place value corresponding to the position of digit 4?
3) What is the value represented by the digit 4?
4) What is the name of the place corresponding to the position of digit 3?
5) What is the place value corresponding to the position of digit 7?
6) What is the value represented by the digit 2?

- Complete the exercise 2.2 in your text book.