Unit : - Directions

Number of Periods : 05

- Clearly understand the pages 96 and 97 in the text book.
- Explain the directions North, East, south and west based on the direction in which the sun rises.
- What is the equipment to identify the directions from any location?

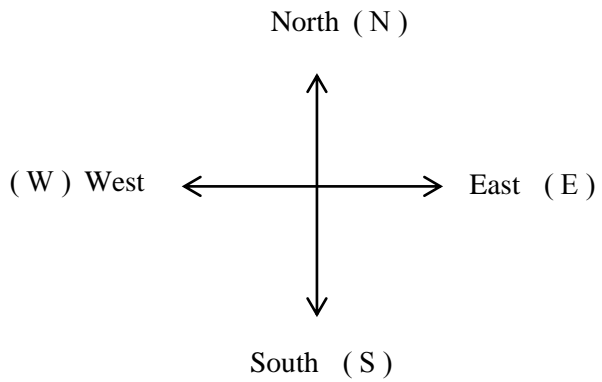

When directions are drawn in a book, the following convention is used.

- Complete the Exercise 8.1 in the page numbers 98and 99.
- Clearly understand the page numbers 99 and 100 in the test book. Identify the main directions and sub directions.

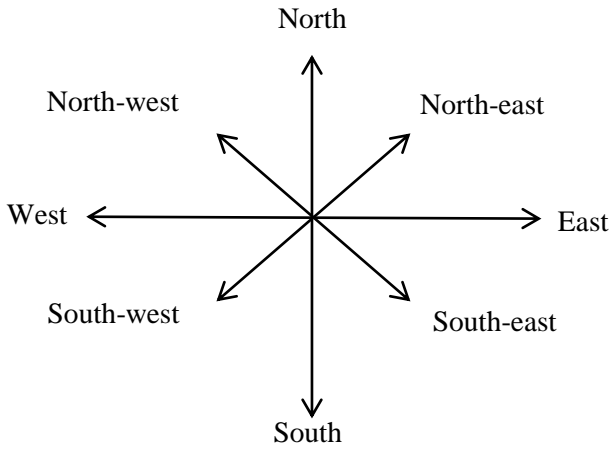

Write the suitable directions for following empty cages.

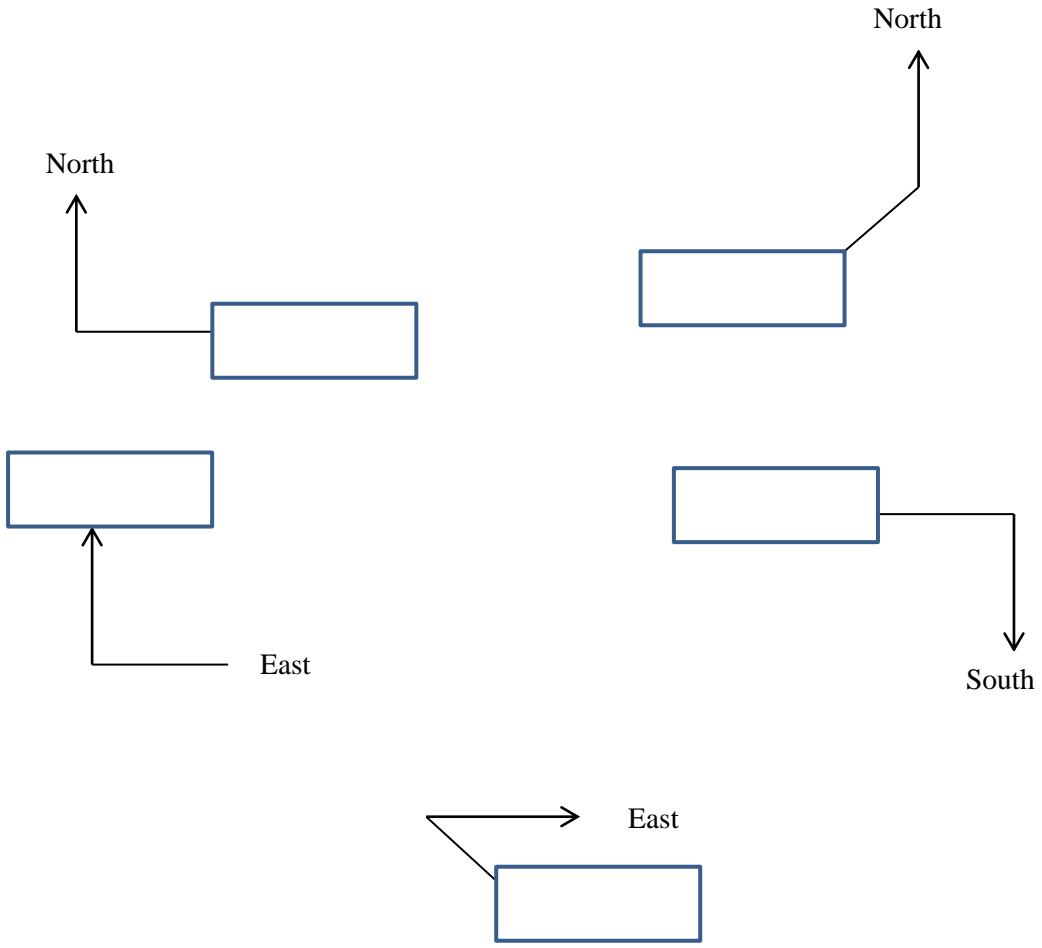

- Complete the exercise 8.2 in the pages 100 to 103 in the text book.

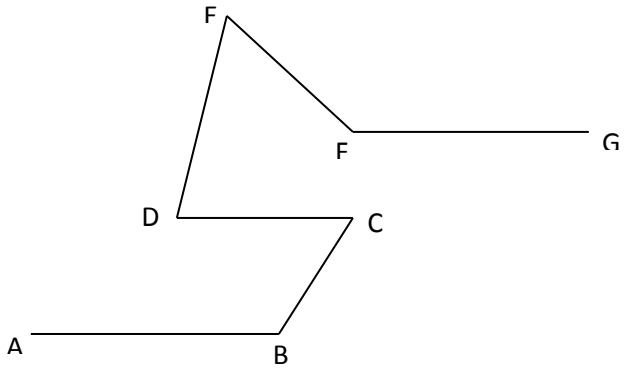

Describe the travelling path from A to G with the directions.

- Clearly Understand the page numbers 103 and 104 in the text book
- Clearly understand horizontal plane, horizontal line, vertical plane and vertical line.

M/Sir

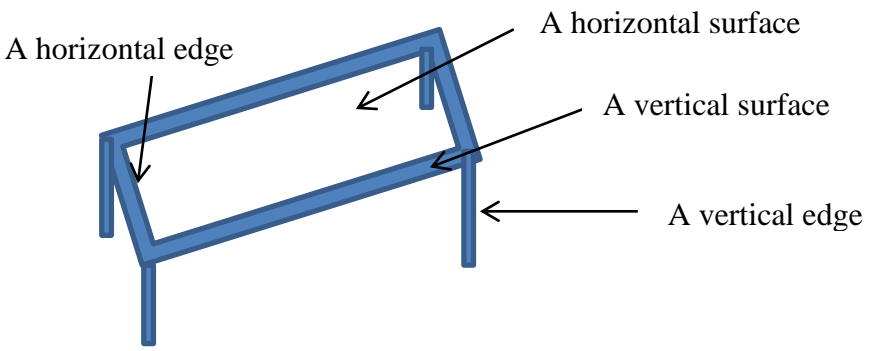

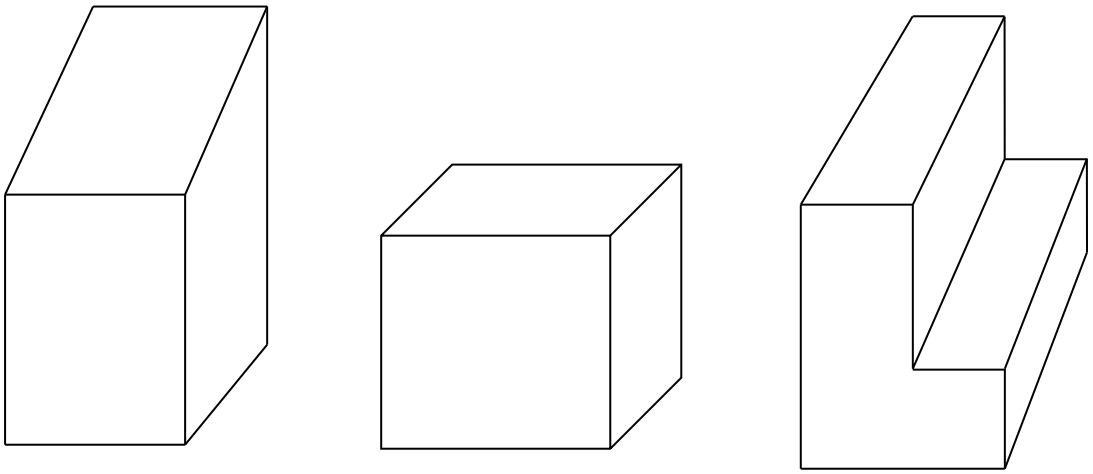

Name horizontal surface, vertical surface, horizontal edge and vertical edge in the following figures.

Any straight line which lies on a horizontal plane is a horizontal line. But any straight line which lies on a vertical plane is not necessarily a vertical line.

- Clearly Understand the page number 105 in the text book.
- Complete the exercise 8.3 in the page numbers 106 and 107.
- Try to clear the doubts you get.
- Correctly answer the 12th question of the revision exercise in the page number 109.

M/Sir