සබරගමුව පළාත් අධ්‍යාපන දෙපාර්තමේන්තුව
சபரகமுவ மாகாண கல்வித் திணைக்களம்
Sabaragamuwa Provincial Department of Education

දෙවන වාර ඇගයීම 2020 | 6 ශ්‍රේණිය
இரண்டாம் தவணை மதிப்பீடு 2020 | தரம் 6
**Second Term Evaluation 2020** | **Grade 6**

විද්‍යාව I, II
விஞ்ஞானம் I, II
**Science** *I, II*

කාලය පැය දෙකයි
2 மணித்தியாலம்
**2 hours**

## Part I

- **Answer all the questions.**
  - **Underline the most suitable answer.**

1. One of the basic features of organisms,

   i. having Mass  ii. Autotrophic.  iii. Reproduction.  iv. limited growth

2. Three main groups of Organisms

   i. Plants, animals, Microorganisms  ii. Fungi, bacteria, virus.

   iii. Plants , bacteria, animals.  iv. Vitus, birds, mammals.

3. A matter having definite shape

   i. hydrogen  ii. Coconut oil  iii. Oxygen.  iv rock.

4.

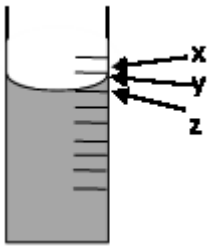

The correct position of eye should be kept when measuring Volumes in Measuring cylinder.

   i.x  ii. Y  iii. Z  iv. X,V,Z

5. The instrument used to observe Micro - organisms

   i. Telescope.  ii. Microscope  iii. Prism.  Iv. hand lens.

6. The living features Shown by microorganisms

   i. nutrition  ii. Reproduction  iii. Growth  iv. All above

7.The substance used to cut the glass.

   i. Gem  ii. Iron  iii . Diamond  iv. Steal.

8. Percentage of consumable water.

   i. 0.1%.  ii. 0.01%  iii. 0.001%  iv. 1%

9. Plant absorb water by

i. leaf ii. Stem iii. root iv. branch

10.Main energy Source is,

i . Earth ii. Moon iii. sun iv. Mars.

11. The biomass. used in Sri Lanka mostly.

i. LP gas ii. Fire wood iii. Oxygen. iv . Petrol

12. Energy Source found in the environment.

i. Charcoal ii. flowing water iii. wind. iv. all above

13. A transparent material

i. coconut oil. ii. Water iii. Fire wood. Iv. Metal sheet

14. Which of the following is not a light Source?

i. Candle. ii. Fire flies iii. Bulb iv. Moon

15. Needs for Sight

i. light. ii. eye iii. eye and light iv .sun

16 A plant not having fibrous root system

i. mango ii. Maize iii. paddy iv. Coconut

17. State of water found in polar region.

i. Ice. ii. Liquid iii. Mist. Iv. vapour.

18.The energy producing Activity

i. reproduction. ii. Growth iii. Respiration iv. nutrition.

19. The basic energy source.

i. Electricity ii. Sun iii. Water. Iv. Crude oil

20. Feel of surface rough or Smooth.

i. Brittleness ii. Texture iii. Hardness. iv. Malleability.

Pant - ii

- Answer 05 questions including the 1st question

01).

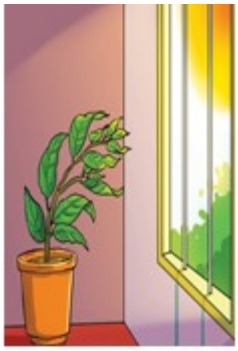

Write the observations and conclusions of the activities given below

Observation……
……

conclution……
……

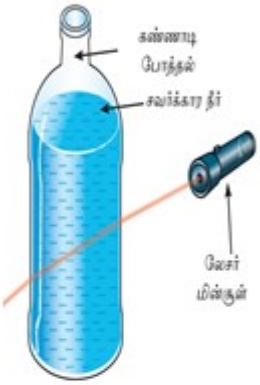


Observation……
……

conclution……
……

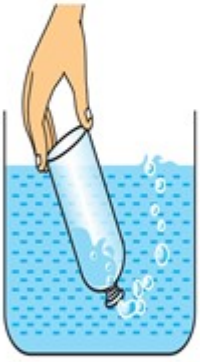

Observation……
……

conclution……
……

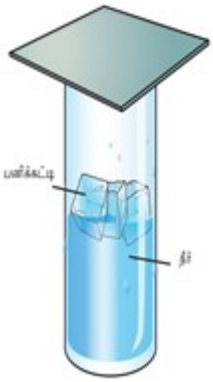


Observation……
……

conclution……
……

(4x4)

02) . Mark (√) for the correct statement and (x) For the incorrect. inside the bracket

i. Carbon Dioxide gas is released in respiration ( )

ii. Volume of things can be measured by thermometer ( )

iii. Some countries use nuclear power to generate electricity. ( )

iv. Eye is the organ which senses Sound. ( )

v. Sound produced by vibrating the air in a papaw tube. ( )

vi. Magnet is used in dry cells. ( )

vii. Salt dissolved in brackish water is very high. ( )

viii. Copper is a magnetic metal. ( )

ix. Stars are luminous objects. ( )

x. Water is used as a transporting media. ( )

xi. . Decorative glasses are transparent. ( )

03). Fill in the blanks using the words given in the bracket
(Oxygen/ heat / carbon dioxide / copper / vibrating / Light / paramecium /Water/shape autotrophic / marine water)

i. A substance can be drawn into thin sheet by hammering…….

ii. Sound is produced by……. things

iii . ……is important for organisms.

iv. ……is exist as gaseous state

v. When burning things …… and ……. are emitted.

vi. Gases do not have definite ……..

vii. ……..can be seen in plants only.

viii. ……is a Micro-organism.

ix. Most parts of hydrosphere is…….

x. Plants in take……..from the atmosphere for photosynthesis

04)

Match the suitable answer

| | |
|---|---|
| i. Water exist in solid state | Decorated glass |
| ii. Increasing the size of organisms. | brackish water |
| iii. Plants produce food | Celsius |
| iv. Increasing length by pulling and returns to initio position | ice |
| v. Water in lagoons | growth |
| vi. Used to Measure the temperature | photosynthesis |
| vii. Ability to do a work | sodium chloride |
| viii. Sounds that are not rhythmic | noise |
| ix. Translucent material | Elastic |
| x. Material with high hardness | Energy |
| xi. A mineral dissolved in seawater. | Diamond |

05)

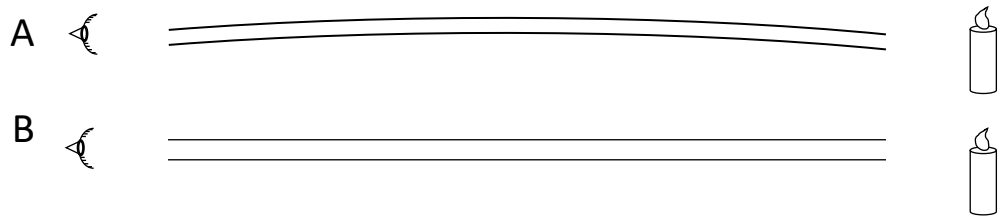

The figure shown below is an experiment done by two students of grade 6

i. Which instance the flame can be seen among A and B? (1)
ii. What is the reason for that? (2)
iii. draw diagrams to show light ray and light beam

Light beam ……(2)

Light ray ……(2)

iv. Describe the path of light ray. (1)

v. Name two luminous objects. (2)

vi. Fill in the blank in the energy transformation in an electric bulb

Electric energy → ……(1)

06) **A)** . Students of grade six used the following tools during the observation in a field trip in the school garden.( hand lens / prism / crucible tongue / jam bottle /garden spoon / scissors / Petri dish)

**Name the tools / instruments suitable for the following activities**

i. Remove a leaf from the plant……
ii. Observe the mist covered on the leaf……
iii. Catch a grasshopper and put into the bottle……
iv. Count the number of legs in an ant…….
V. Observe the organisms inside the soil……
vi. Observe the colours in the sunlight…….

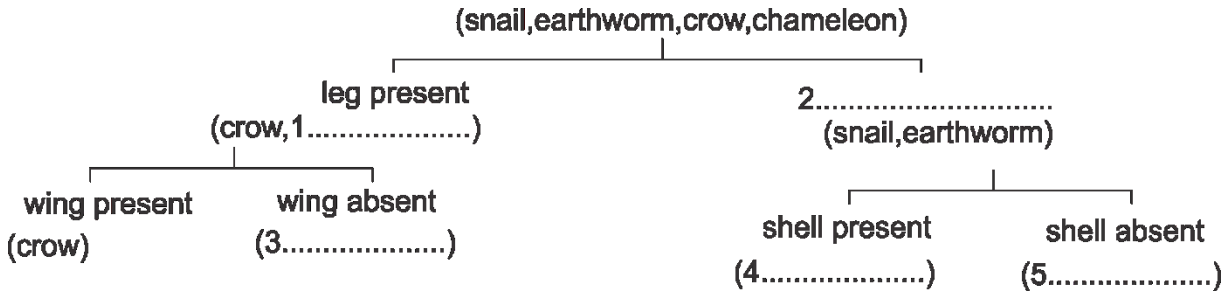

**B).**
Student classified the animals they observed in the field trip in a dichotomous Key. Fill in the blanks in the dichotomous key.